Factor Bugs

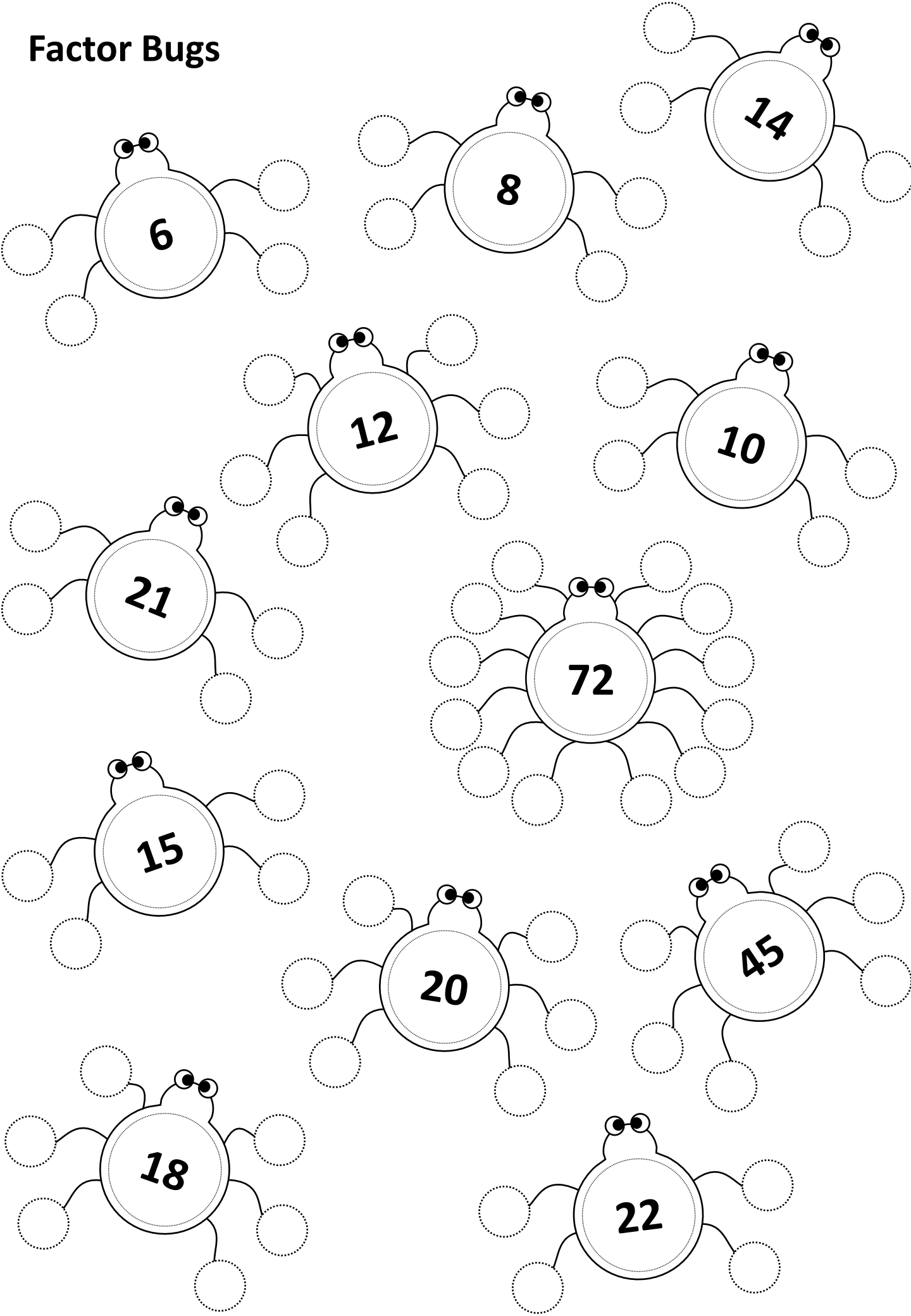

Square Bugs and Prime Bugs

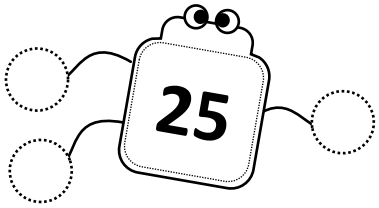

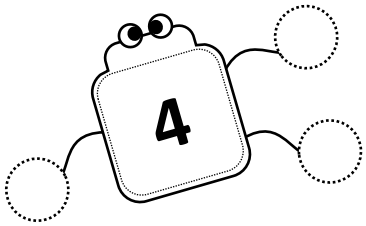

All these bugs have an ……. number of legs

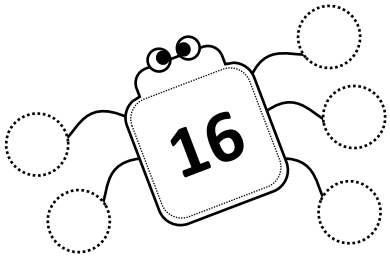

They are all ……. numbers

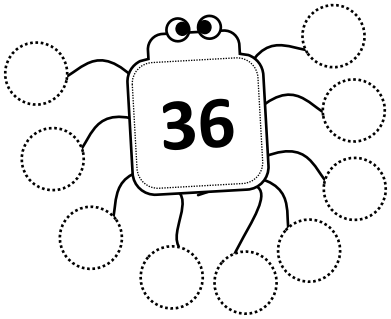

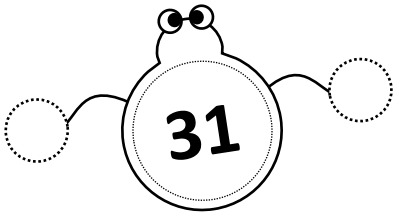

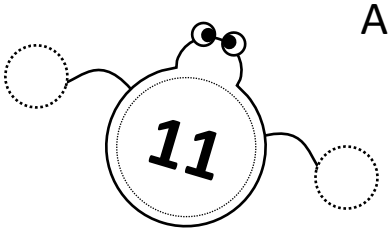

All these bugs have ……. legs.

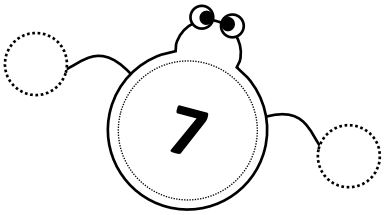

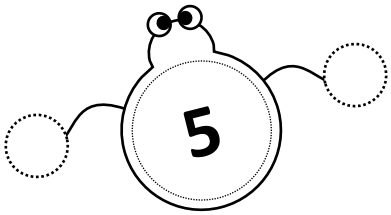

They are all ……. numbers

Find the factors of:

50: …….. …….. …….. …….. …….. ……..

26: …….. …….. …….. ……..

9: …….. …….. ……..

24: …….. …….. …….. …….. 6 …….. 12 ……..

52: …….. …….. …….. 13 …….. ……..